WINKELARTEN

zwischen 0° und 90°	genau 90°	zwischen 90° und 180°
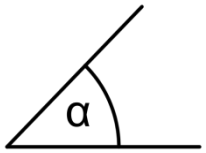	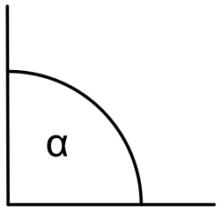	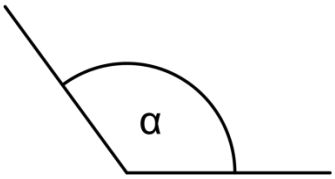
genau 180°	zwischen 180° und 360°	genau 360°
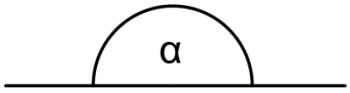	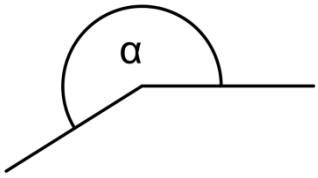	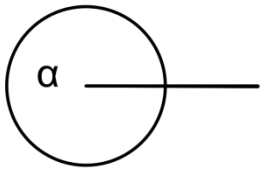
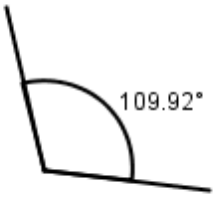	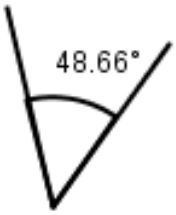	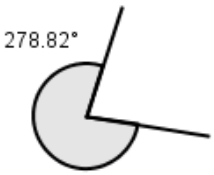
Zeichne 3 verschiedene Winkel in die unteren Kästchen und schreibe darunter, um welche Winkelart es sich handelt.		